What relation are you?

Student worksheet

1. **A map of the Himalayas.** A place is at height x m above sea level. Where is it on the map?	2. **People who were eligible to vote in the last General Election.** Who did you vote for?
3. **People who voted in the last General Election.** Who did you vote for?	4. **You and your friends** Who do you and your friends follow on Twitter?
5. **All real numbers** A number is rounded to the nearest whole number. What is it?	6. **People** What does your right thumb print look like?

© Crown Copyright unless indicated otherwise.
Last updated 27-Jan-16
https://dev.undergroundmathematics.org/thinking-about-functions/what-relation-are-you/worksheet/